**Precalculus**
**Lesson 6.3: Properties of the Trigonometric Functions**
**Mrs. Snow, Instructor**

**Finding the exact value of a trig function and graph**

(a) $\sin \frac{17\pi}{4}$

(b) $\cos(5\pi)$

(c) $\tan \frac{5\pi}{4}$

SIGNS OF THE TRIGONMETRIC FUNCTIONS

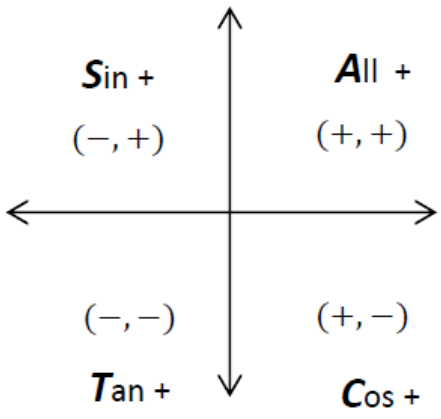

Looking at the Cartesian Plane remember the signs of x and y in each of the quadrants. Superimpose this with the location of **t,** and you can determine the appropriate sign for each trig function.

A little mnemonic to remember which trig function is positive in which quadrant is:

***A***ll ***S***tudents ***T***ake ***C***alculus

| | |
|---|---|
| If $sin\ \theta < 0$ and $cos\ \theta < 0$, name the quadrant in which the angle $\theta$ lies. | Find the sign of the expression if the terminal point is determined by t in the given quadrant. $\cos t \cdot \sin t, \quad quadrant\ II$ |

**Fundamental Trigonometric Identities**

**Trigonometric Identities –**In mathematics, trigonometric identities are equalities that involve trigonometric functions and are true for every single value of the occurring variables**.** The relationship between our basic trig functions and their reciprocals are the **Reciprocal Identities** we also need to know another 3 important identities know as

**Reciprocal Identities**

$$csc\theta = \frac{1}{sin\theta} \qquad sec\theta = \frac{1}{cos\theta} \qquad cot\theta = \frac{1}{tan\theta}$$

$$tan\theta = \frac{sin\theta}{cos\theta} \qquad cot\theta = \frac{cos\theta}{sin\theta}$$

**Pythagorean Identities**

$$sin^2\theta + cos^2\theta = 1 \qquad tan^2\theta + 1 = sec^2\theta \qquad 1 + cot^2\theta = csc^2\theta$$

**Quotient Identities**

$$\tan\theta = \frac{\sin\theta}{\cos\theta} \qquad \cot\theta = \frac{\cos\theta}{\sin\theta}$$

**Finding exact values using identities**

Given $\sin\theta = \frac{\sqrt{5}}{5}$ $and$ $\cos\theta = \frac{2\sqrt{5}}{5}$, find the exact values of the four remaining trig functions of $\theta$ using identities.

Find the exact value of each expression. Do not use a calculator

a. $\tan 20° - \frac{\sin 20°}{\cos 20°}$

b. $sin^2 \frac{\pi}{12} + \frac{1}{sec^2 \frac{\pi}{12}}$

Given that $\sin\theta = \frac{1}{3}$ and $\cos\theta < 0$, find the exact value of each of the remaining five trig gunctions.

Given that $tan\theta = \frac{1}{2}$ and $\sin < 0$, find the exact value fo each of the reamaining five trig functions.

**Even-Odd Properties of Trigonometric Functions**

A function is considered even if

- $f(-\theta) = f(\theta)$ for all $\theta$ in the domain of the function.

The function is odd if

- $f(-\theta) = -f(\theta)$ for all $\theta$ in the domain of the function.

**Even-Odd Properties**

$$\sin(-\theta) = -\sin\theta \qquad \cos(-\theta) = \cos\theta \qquad \tan(-\theta) = -\tan\theta$$
$$\csc(-\theta) = -\csc\theta \qquad \sec(-\theta) = \sec\theta \qquad \cot(-\theta) = -\cot\theta$$

**Find the exact values of:**

a) $\sin(-45\,°)$

b) $\cos(-\pi)$

c) $\cot\left(-\frac{3\pi}{2}\right)$

d) $\tan\left(-\frac{37\pi}{2}\right)$